	Nombre del docente: Evelyn Fernández	Asignatura: Matemáticas
	Primero Primaria	

Nombre: _____ Fecha: _____

Relaciona con flechas los siguientes números y símbolos:

5	VI
7	VIII
1	IV
10	V
4	III
8	IX
3	II
6	X
9	I
2	VII

edufichas.com

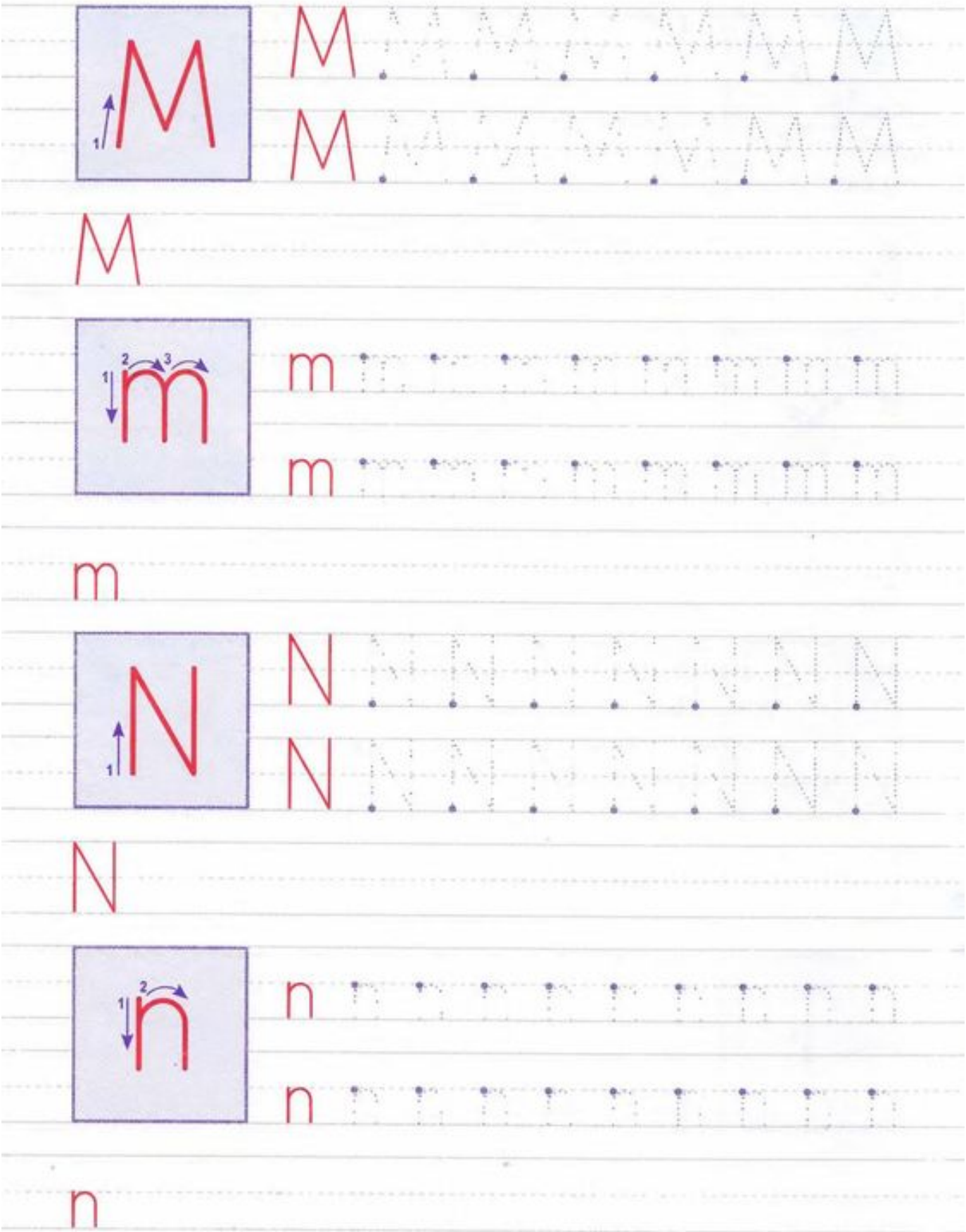
M
M
M
M
m
m
m
m
N
N
N
N
n
n
n
n

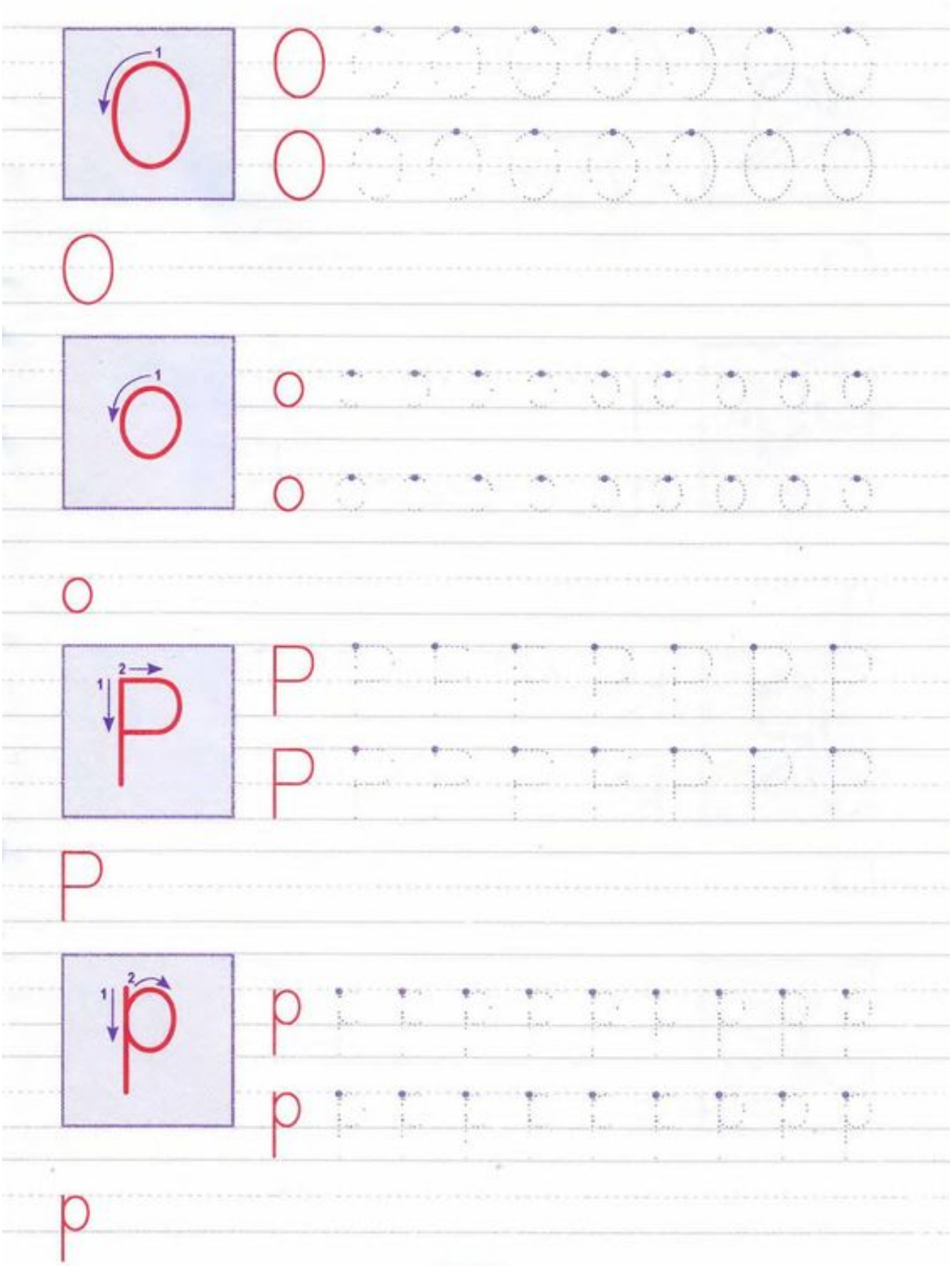
1
O
O
O
1
o
o
o
2
1
P
P
P
P
2
1
p
p
p
p

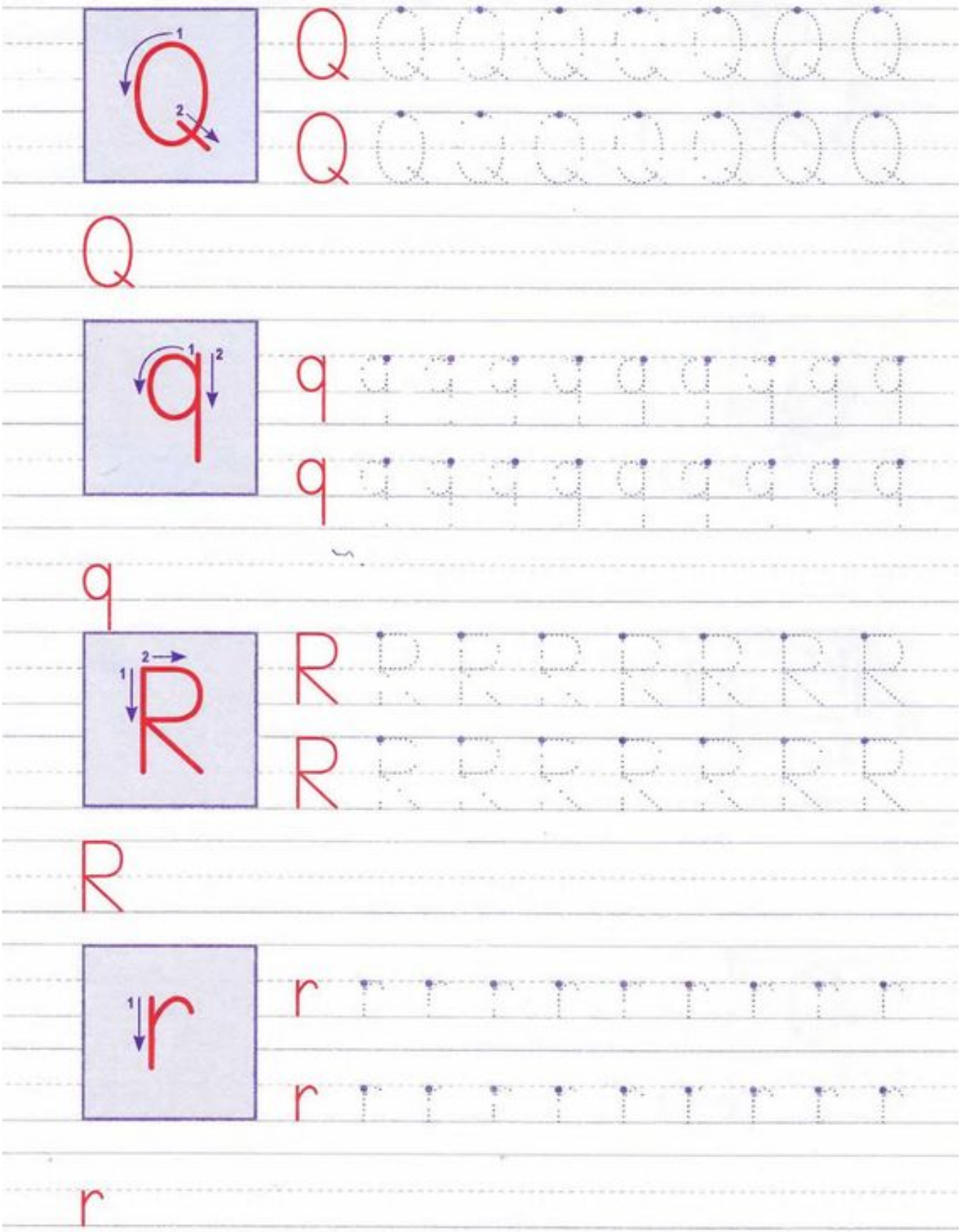
Q
Q
Q
q
q
q
R
R
R
r
r
r

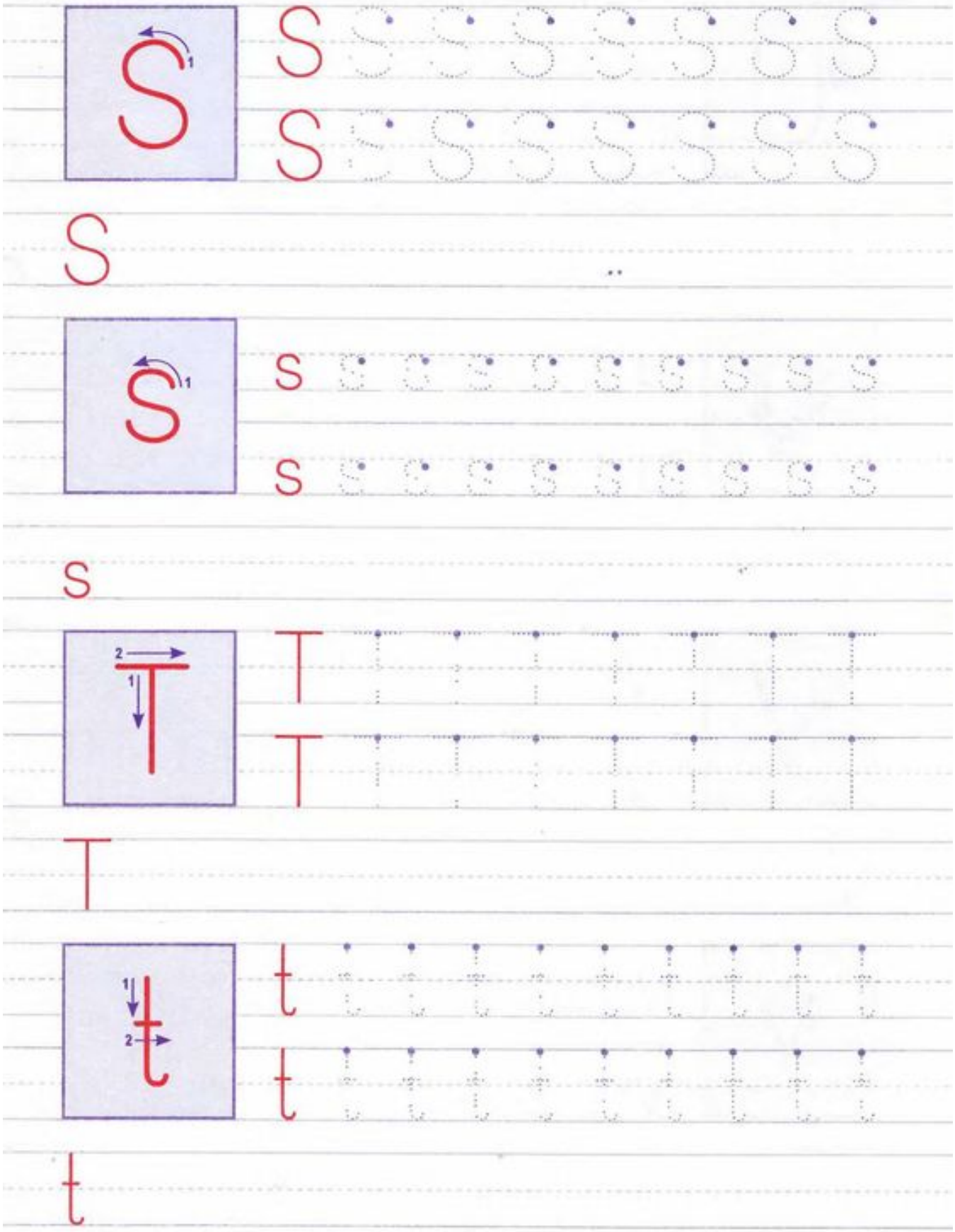
S
S
S
S
S
S
S
S
S
T
T
T
T
t
t
t

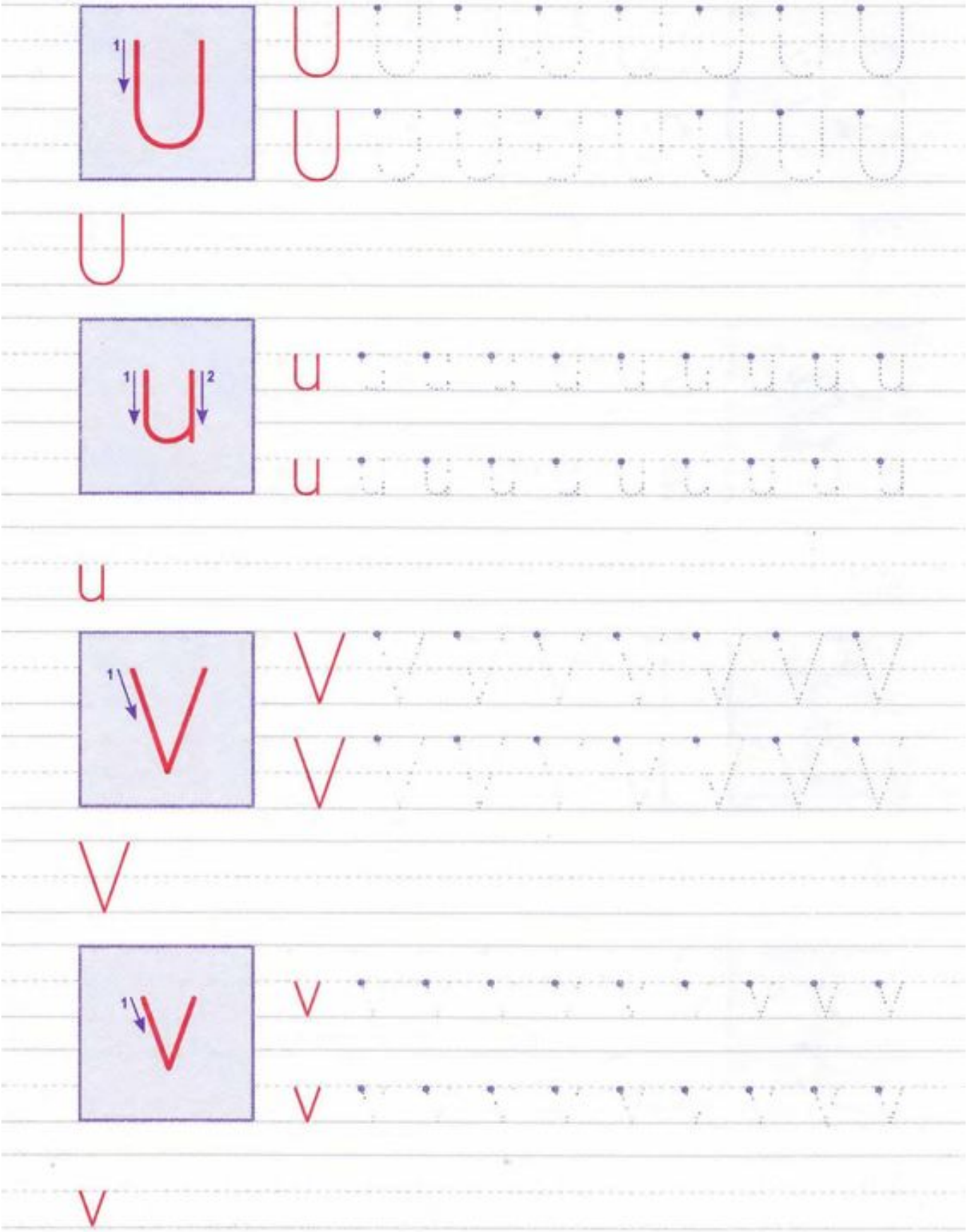
U
U
U
U
U
u
u
u
u
u
V
V
V
V
V
v
v
v
v
v

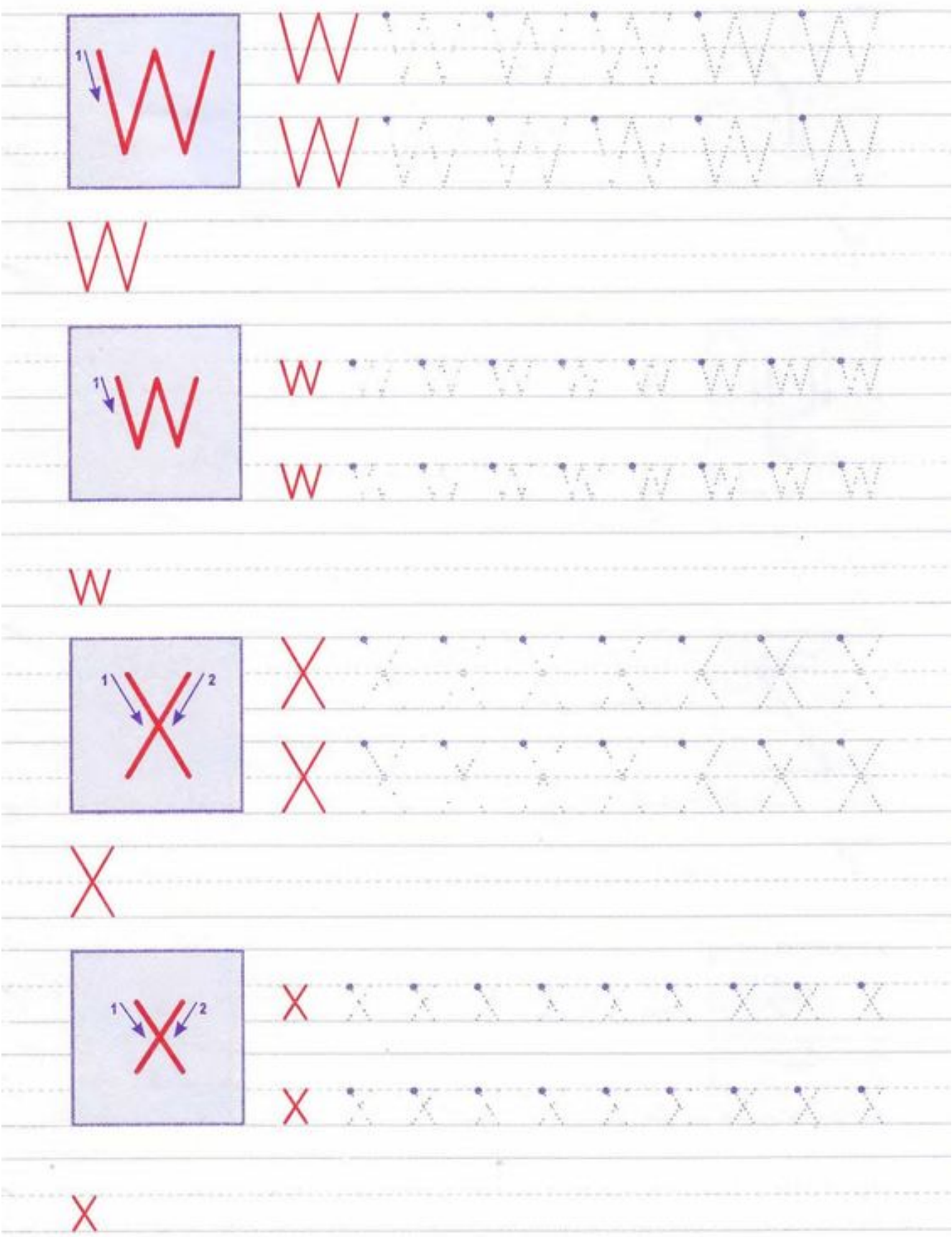
1
W
W
W
W
1
W
w
w
w
1
2
X
X
X
1
2
X
X
X

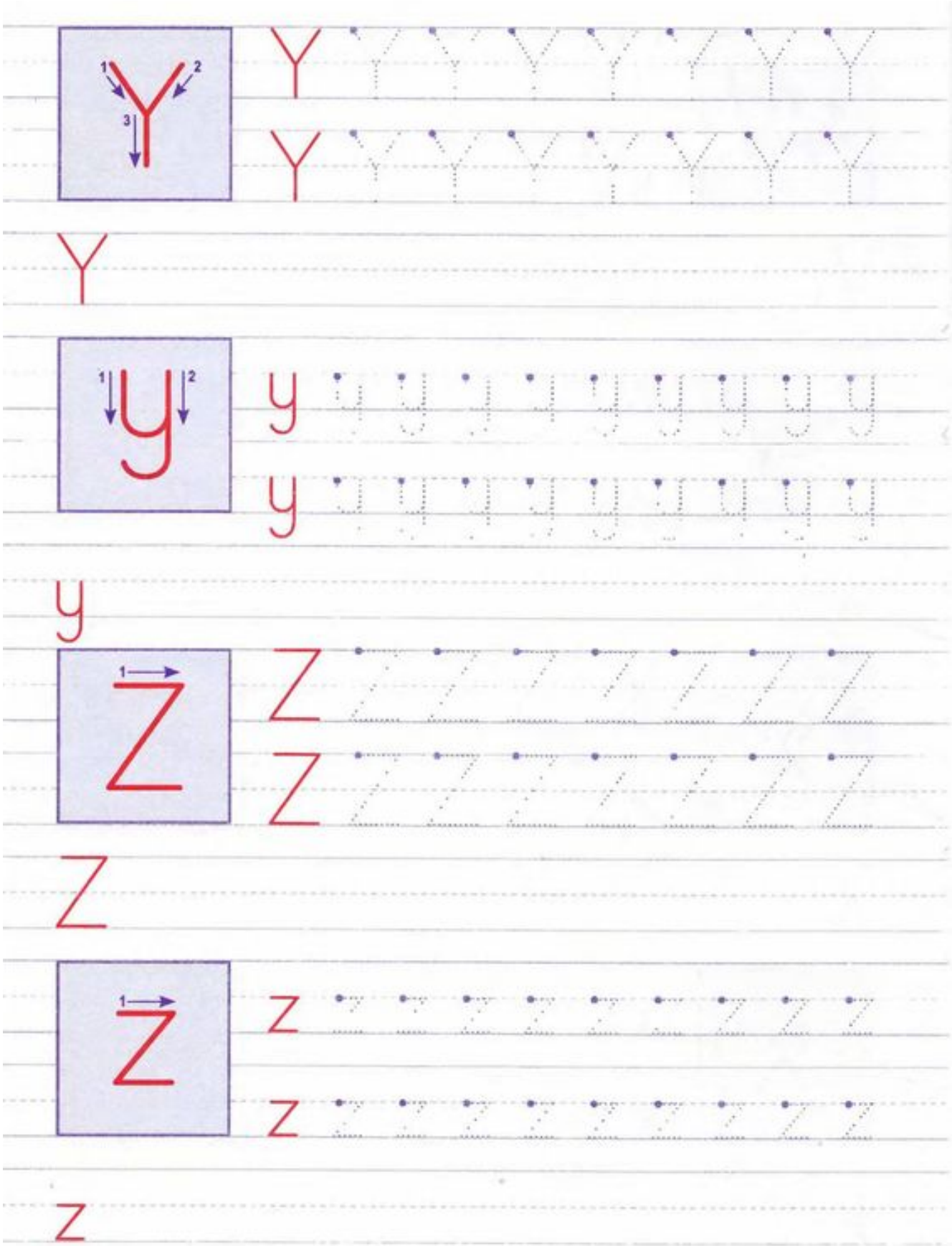
1
2
3
Y
Y
Y
Y
1
2
y
y
y
y
1
Z
Z
Z
Z
1
Z
Z
Z
Z